# Stippenblad zwammen

## Getalbeelden

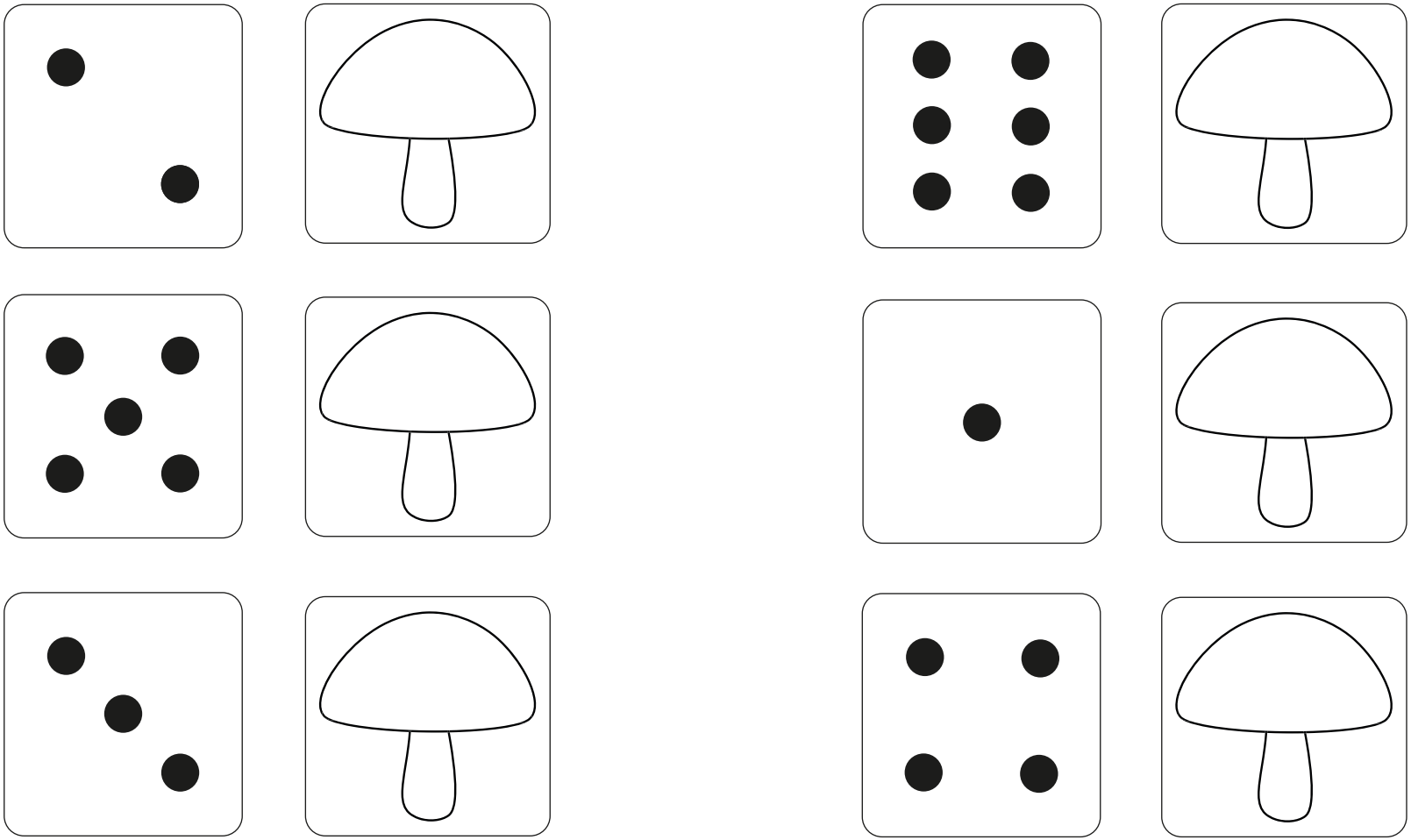

Teken het aantal stippen in de paddenstoel ernaast.

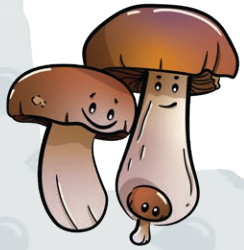

# Stippenblad zwammen

## Cijfers & getalbeelden

| | |
|---|---|
| 4 | |
| 1 | |
| 6 | |

| | |
|---|---|
| 5 | |
| 3 | |
| 2 | |

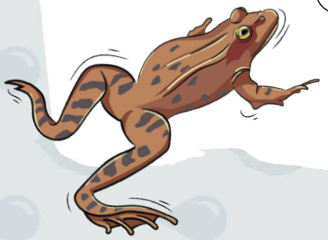

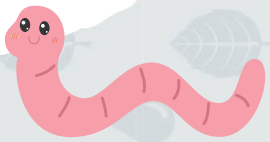

Teken het aantal stippen in de paddenstoel ernaast.

# Stippenblad zwammen

## Getalbeelden & cijfers

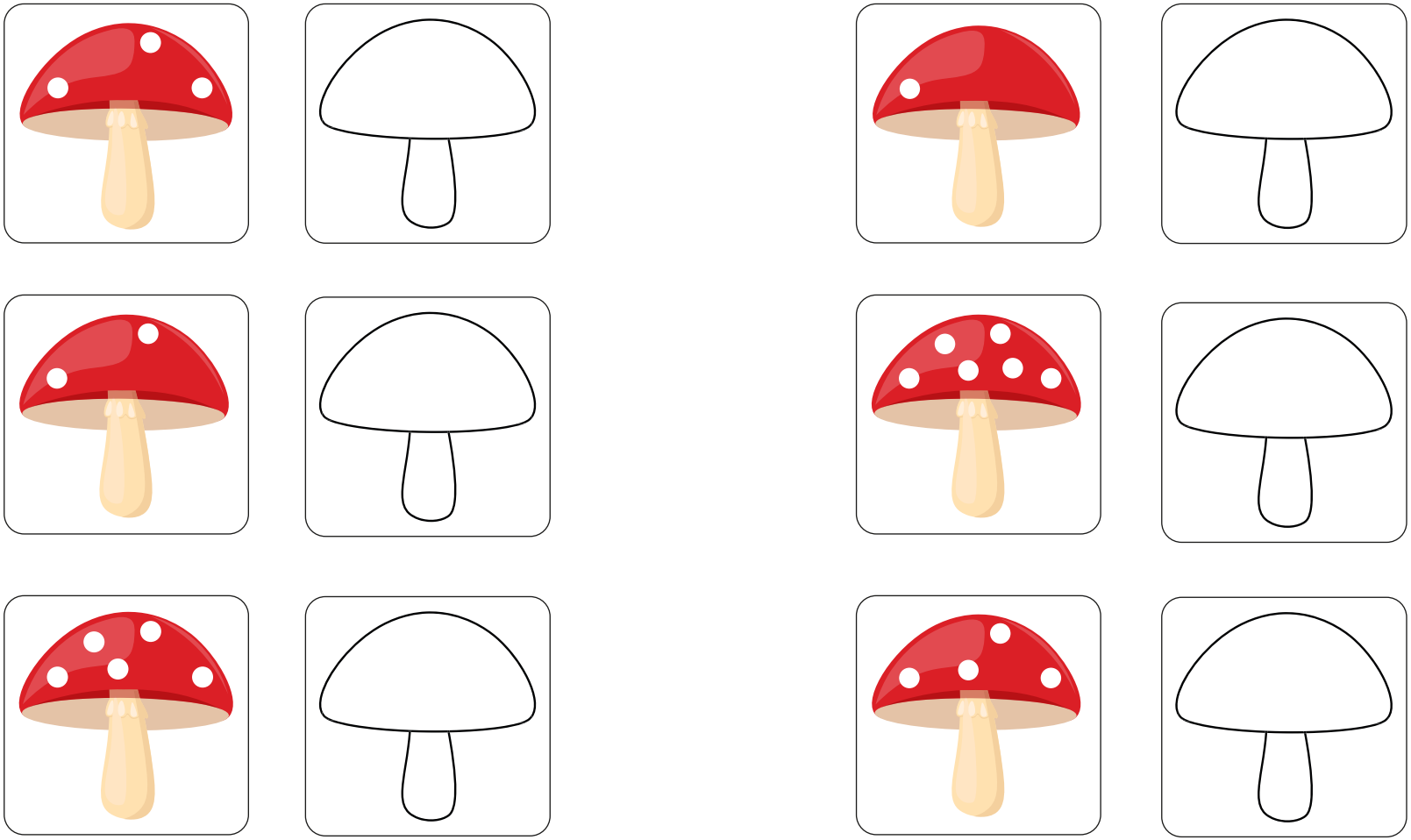

Hoeveel stippen tel jij?

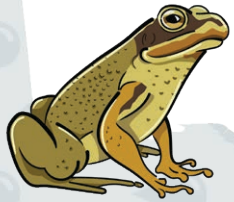

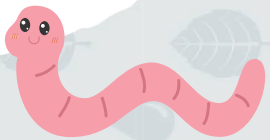

Schrijf het cijfer in de paddenstoel ernaast.